3 Levels

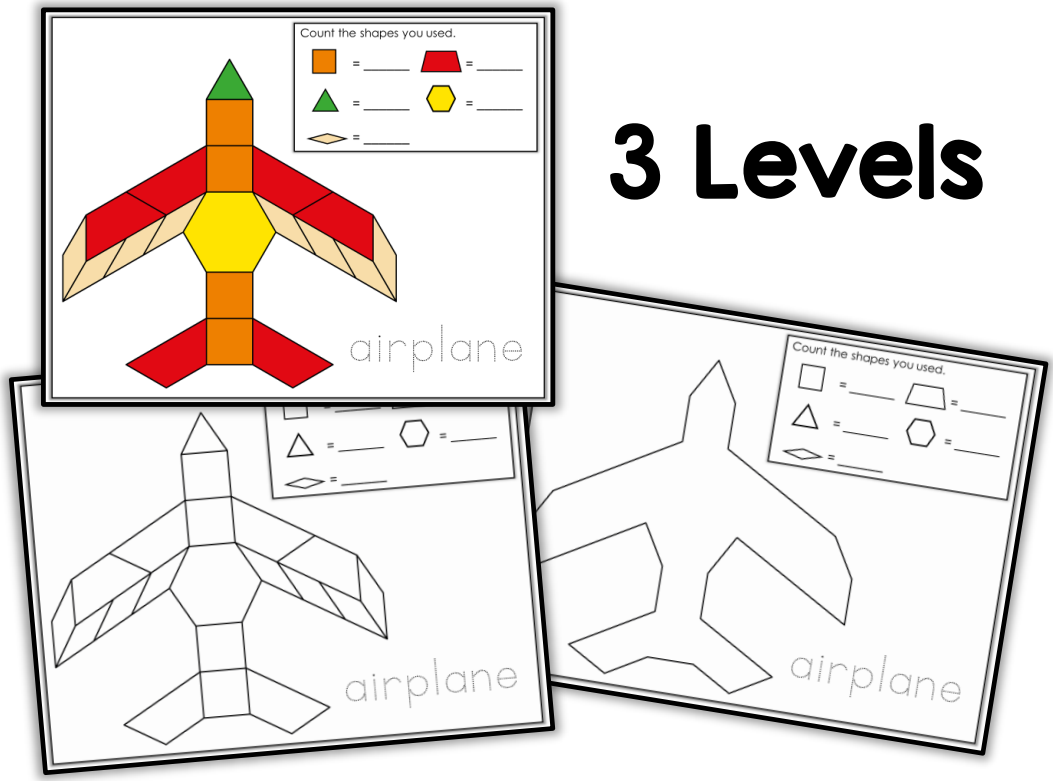
Count the shapes you used.
airplane
Count the shapes you used.
airplane

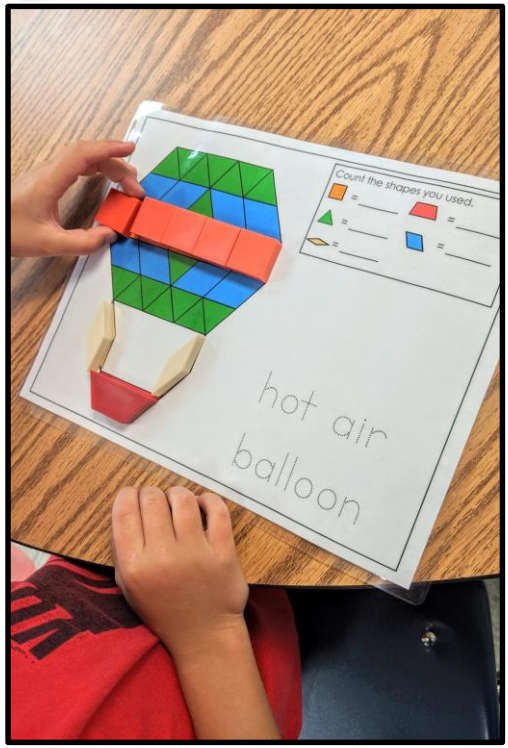

Count the shapes you used.
airplane

Count the shapes you used.
hot air
balloon

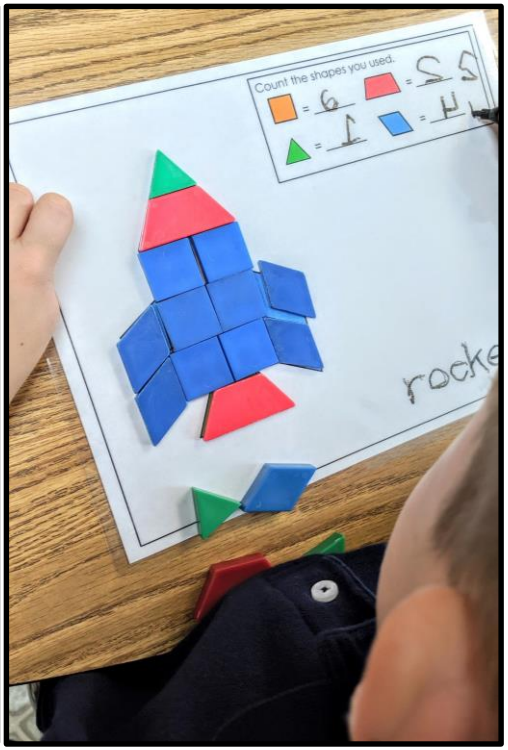
Count the shapes you used.

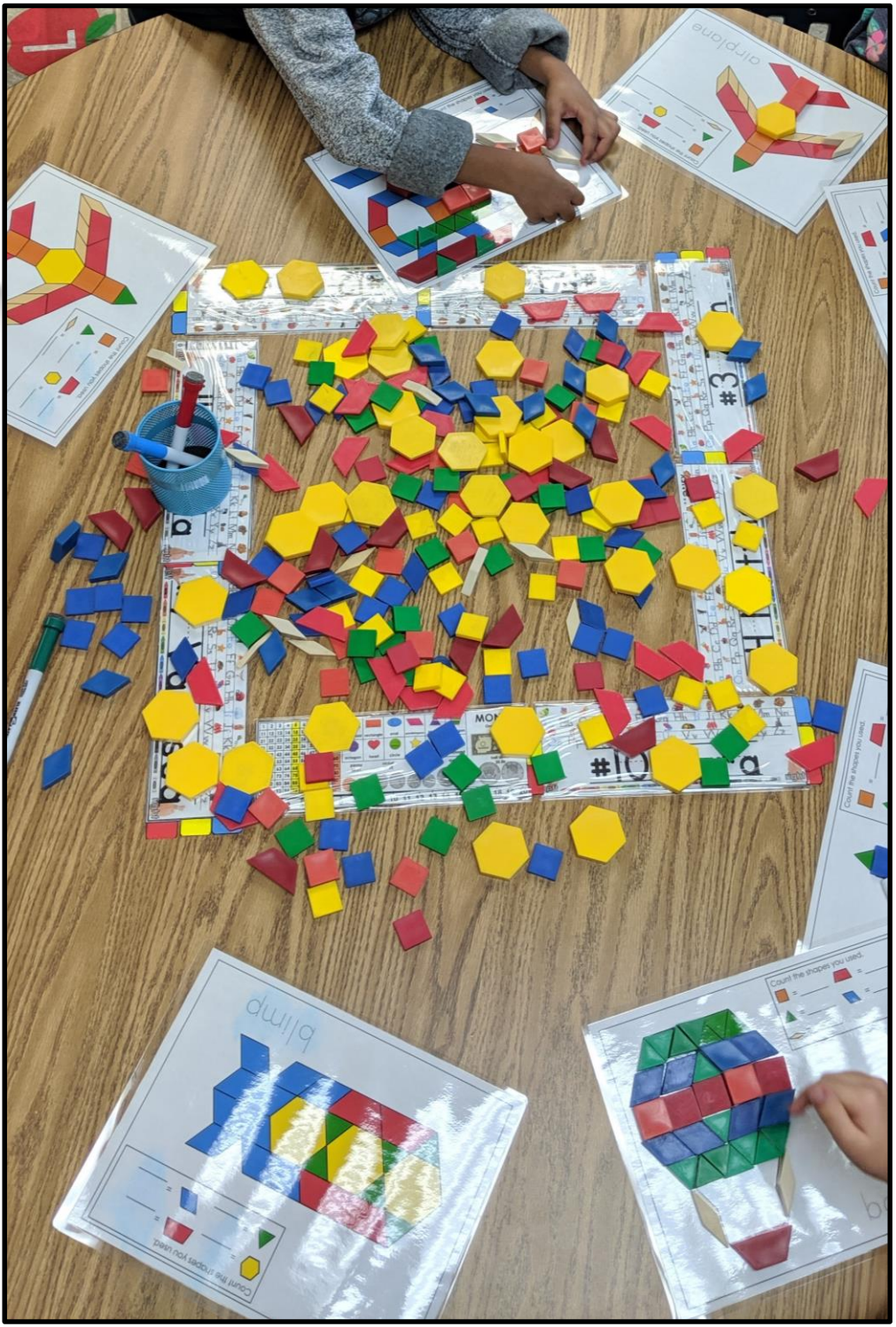
airplane
blimp

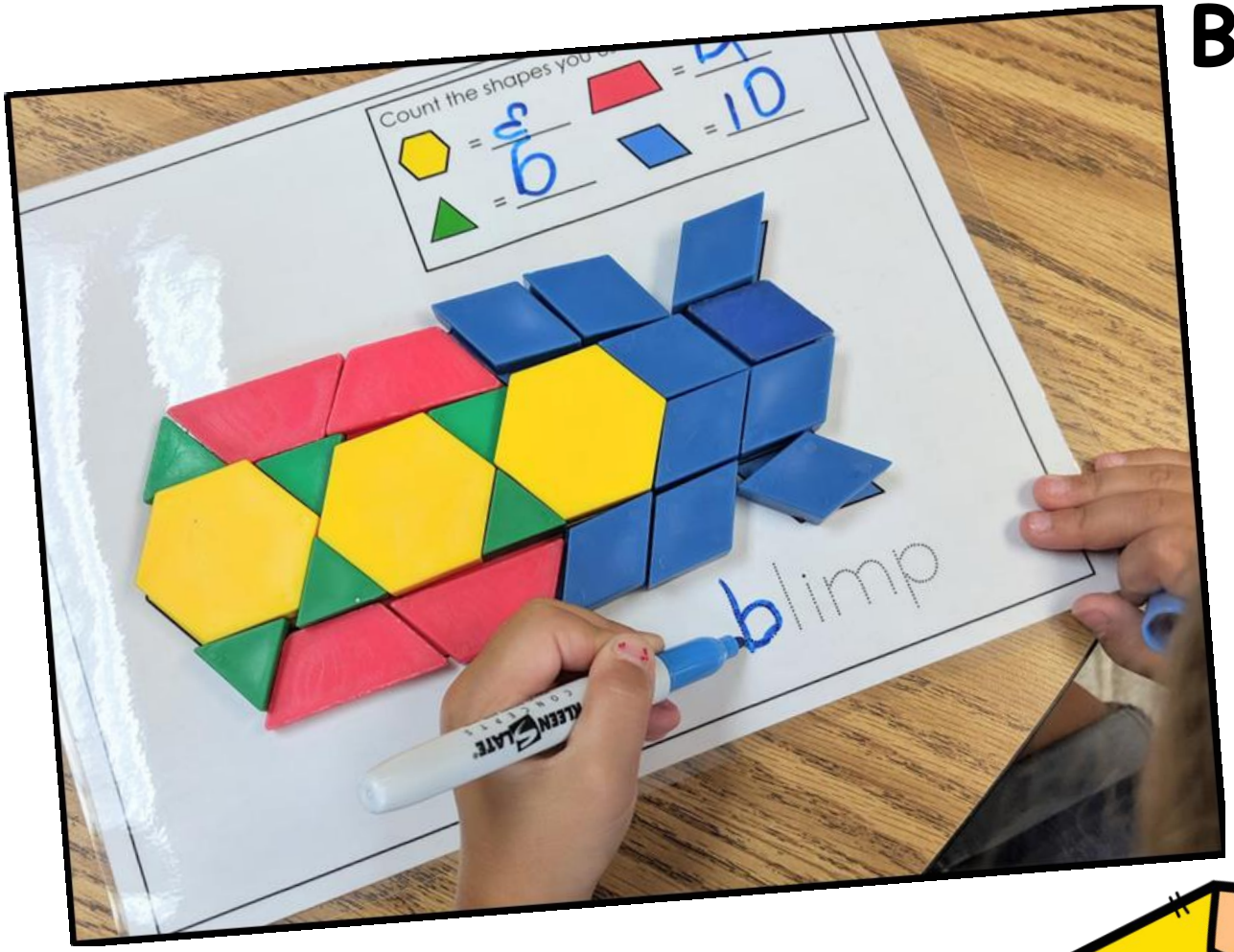

Build It With Shapes

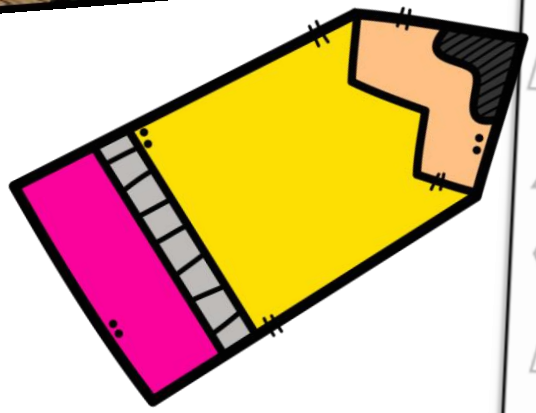

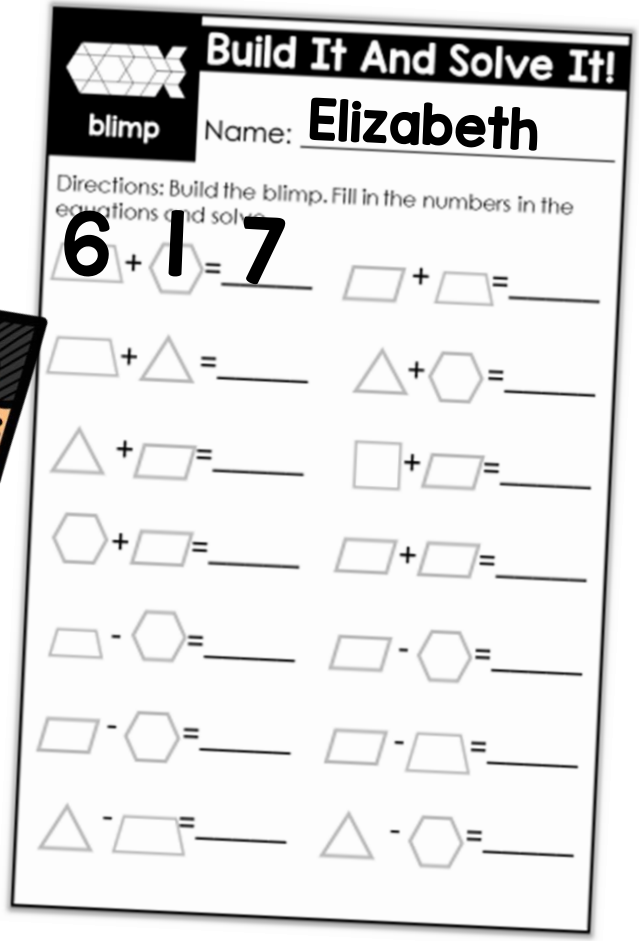

Build the picture with pattern blocks. Trace the word. Count the shapes and write the number in the blank.

Solve The Equations

Plug in the numbers to the equations and solve.