VALENTINES DAY

Build it with shapes and solve

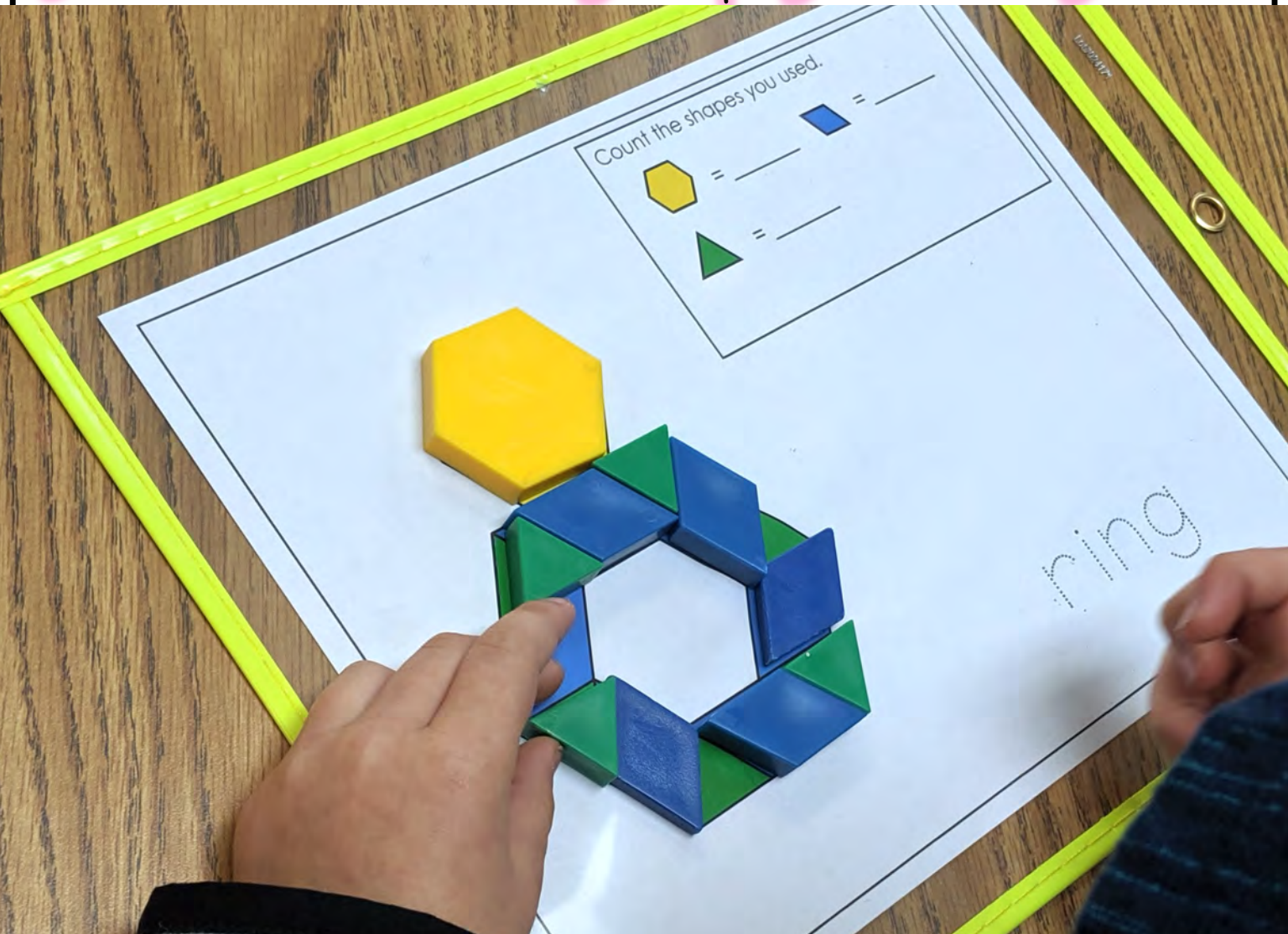

VALENTINES DAY

Build it with shapes and solve

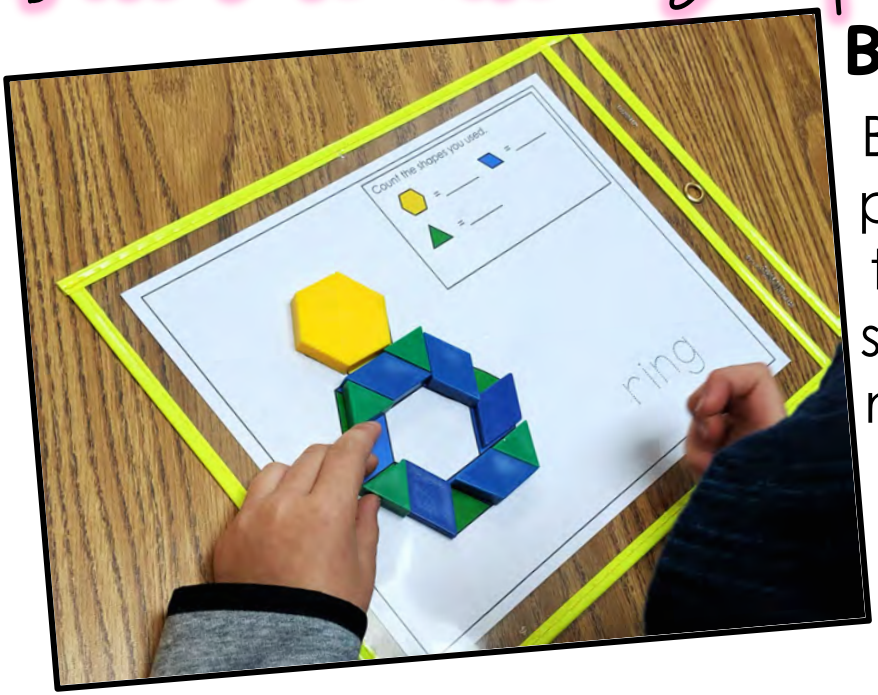

Build It With Shapes

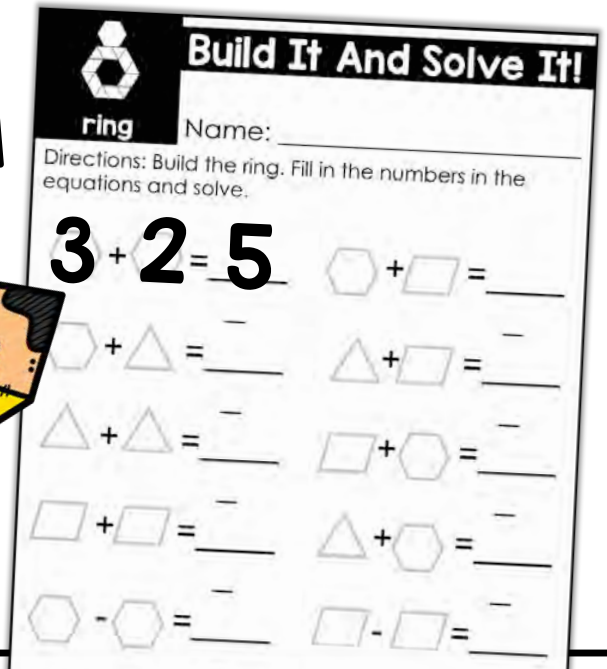

Build the picture with pattern blocks. Trace the word. Count the shapes and write the number in the blank.

Solve The Equations

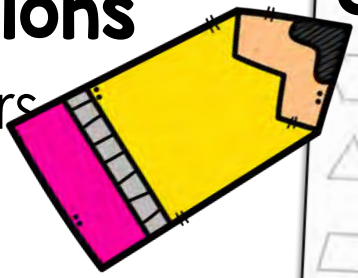

Plug in the numbers to the equations and solve.

VALENTINES DAY

Build it with shapes and solve

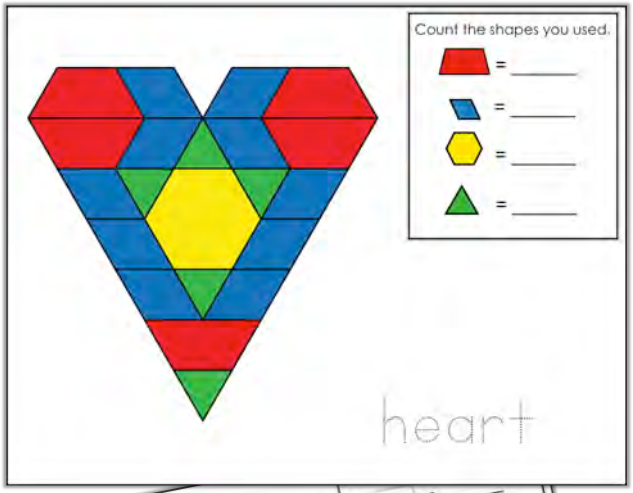

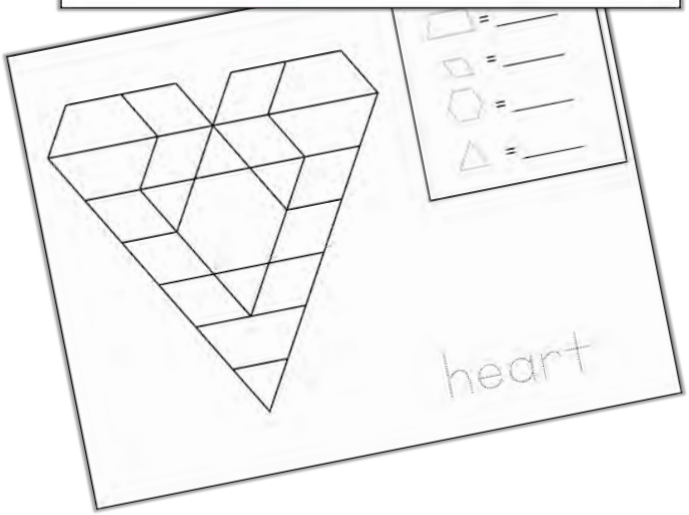

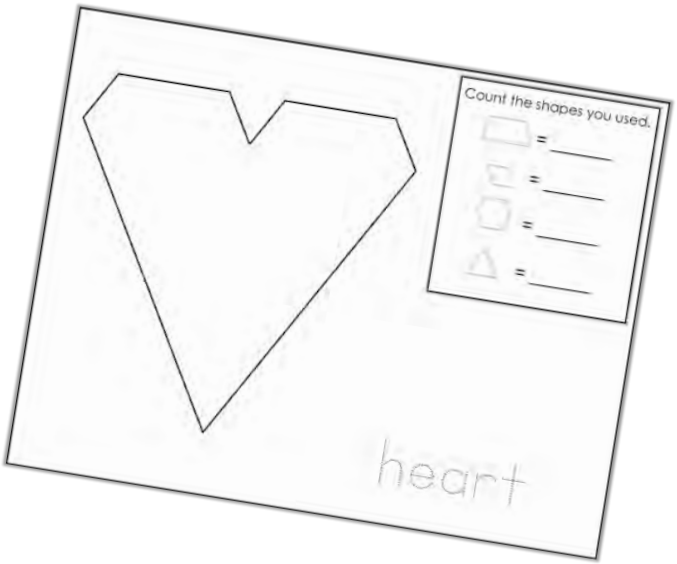

3 Levels

Differentiate for your students with 3 different puzzle levels.